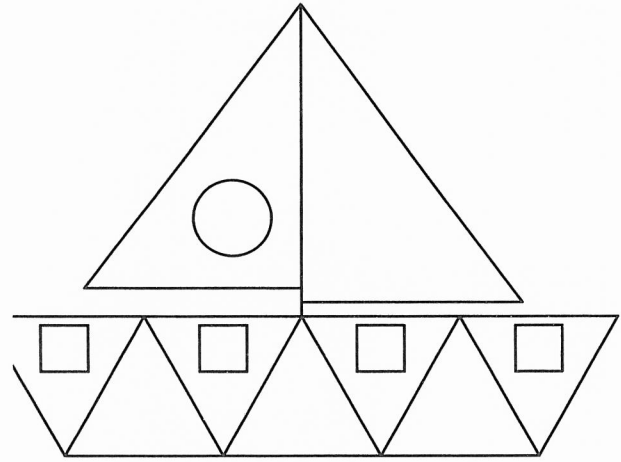



TVARŮ

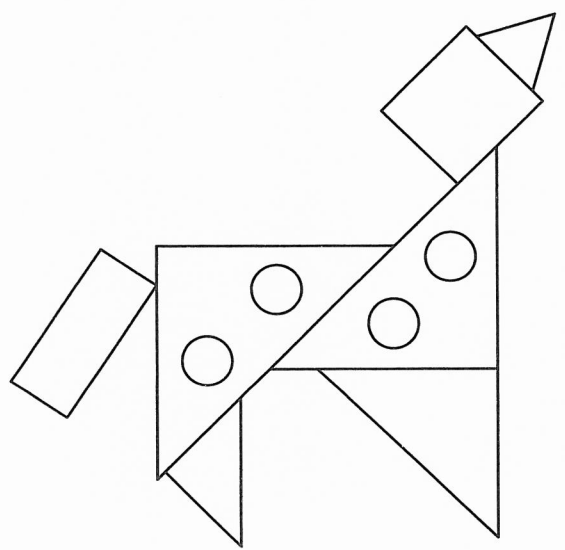
zoruj, počítej a zapiš počet jednotlivých geometrických tvarů.



□ _____
○ _____
△ _____



□ _____
○ _____
△ _____
▭ _____



□ _____
○ _____
△ _____
▭ _____